Cambridge Assessment International Education

Cambridge Lower Secondary Sample Test

For use with curriculum published in September 2020

Science Paper 2

Stage 7

45 minutes

Name .....

No additional materials are needed.

INSTRUCTIONS

- Answer **all** questions.
- Write your answer to each question in the space provided.
- You should show all your working on the question paper.

INFORMATION

- The total mark for this paper is 50.
- The number of marks for each question or part question is shown in brackets [ ].

© UCLES 2020

1 Put the structures in order from **largest** to **smallest**.

organ system **cell** **organ** **tissue**

largest .....

.....

.....

smallest .....

[1]

2

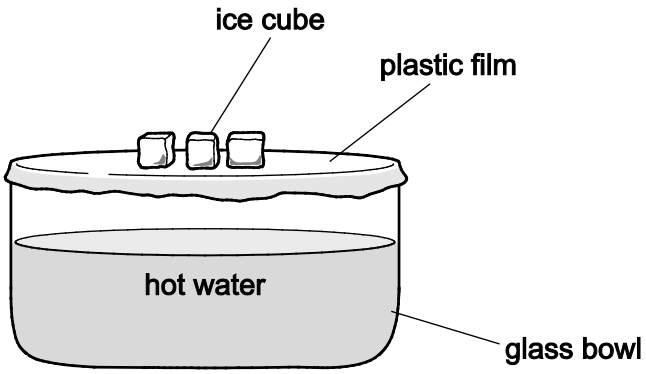

Mia uses a simple experiment to show some of the processes which occur during the water cycle.

(a) Write down **three** processes in the water cycle which Mia's experiment shows.

1 .....

2 .....

3 .....

[3]

(b) Write down one **other** process which occurs during the water cycle.

..... [1]

3 Oliver has a piece of grey magnesium.

He heats the magnesium in air.

The magnesium reacts with oxygen to make a compound.

The compound is a white powder.

(a) Name the compound made.

..... [1]

(b) When magnesium reacts with oxygen there is a chemical reaction.

Suggest how Oliver knows a chemical reaction has occurred.

..... [1]

(c) **(i)** Oxygen gas is an element.

In the box draw a particle model to describe oxygen gas.

Use O as a particle of oxygen.

[1]

(ii) The solid compound formed in the reaction contains a magnesium particle and an oxygen particle.

In the box draw a particle model to describe the solid compound.

Use O as a particle of oxygen and ● as a particle of magnesium.

[1]

4 Yuri finds some information on the internet about organisms which live in the Amazon rainforest.

Trees produce fruit and nuts.

Jaguars eat tapirs.

Boa constrictors eat sloths.

Macaws, monkeys, agoutis, tapirs and sloths eat the fruit and nuts on the trees.

Monkeys are eaten by eagles.

(a)

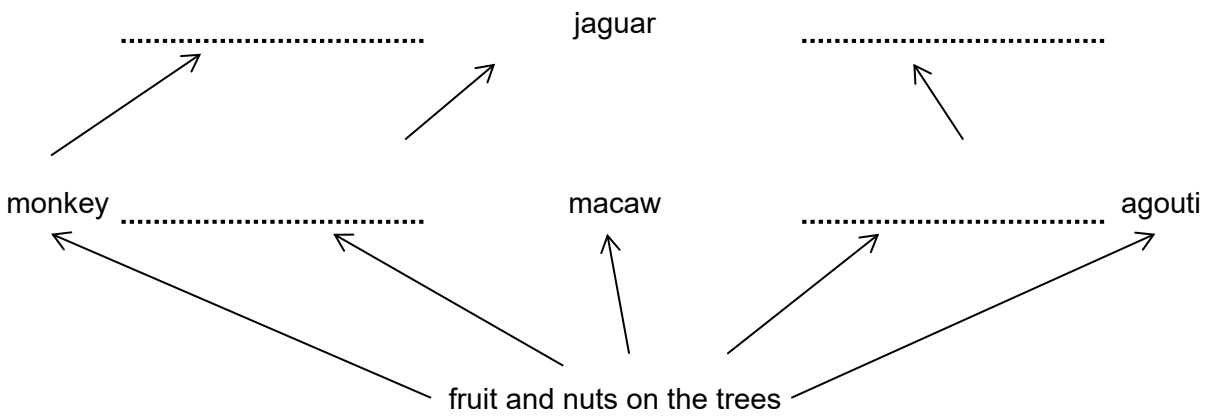

Yuri uses the information to write a food web.

Complete his food web.

[2]

(b) What do the arrows in the food web show?

..... [1]

(c) How many **primary** consumers are there in this food web?

..... [1]

(d) There are **decomposers** in the rainforest.

(i) Name an example of a decomposer.

..... [1]

(ii) What do decomposers feed on?

..... [1]

5 Metals are electrical conductors.

State three **other** physical properties of **most** metals.

1 .....

2 .....

3 .....

[3]

6 Energy can be transferred from one form into another form.

(a) A light source transfers 20 J of energy into 4 J of light and some heat energy.

(i) Calculate how much energy is transferred into heat energy.

..... J [1]

(ii) Describe what happens to this heat energy.

..... [1]

(b) A microphone transfers sound energy into 120 J of electrical energy and 30 J of heat energy.

Calculate how much sound energy is transferred.

..... J [1]

(c) Look at the pictures.

Complete the energy transfer for each picture.

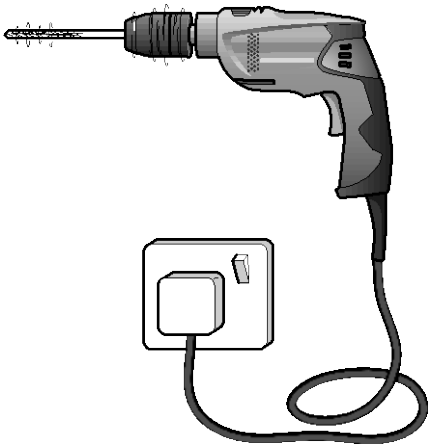

electric drill

..... energy → 1 .....

2 .....

3 .....

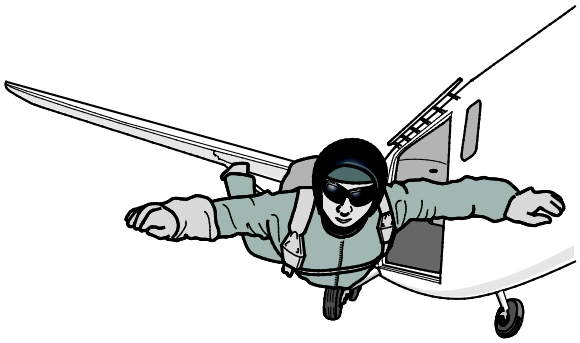

sky diver falling out of a plane

..... energy ⟶ 1 .....

2 .....

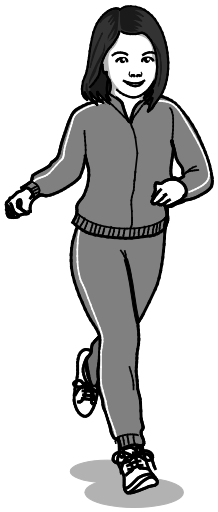

girl running

..... energy ⟶ 1 .....

2 .....

[3]

7

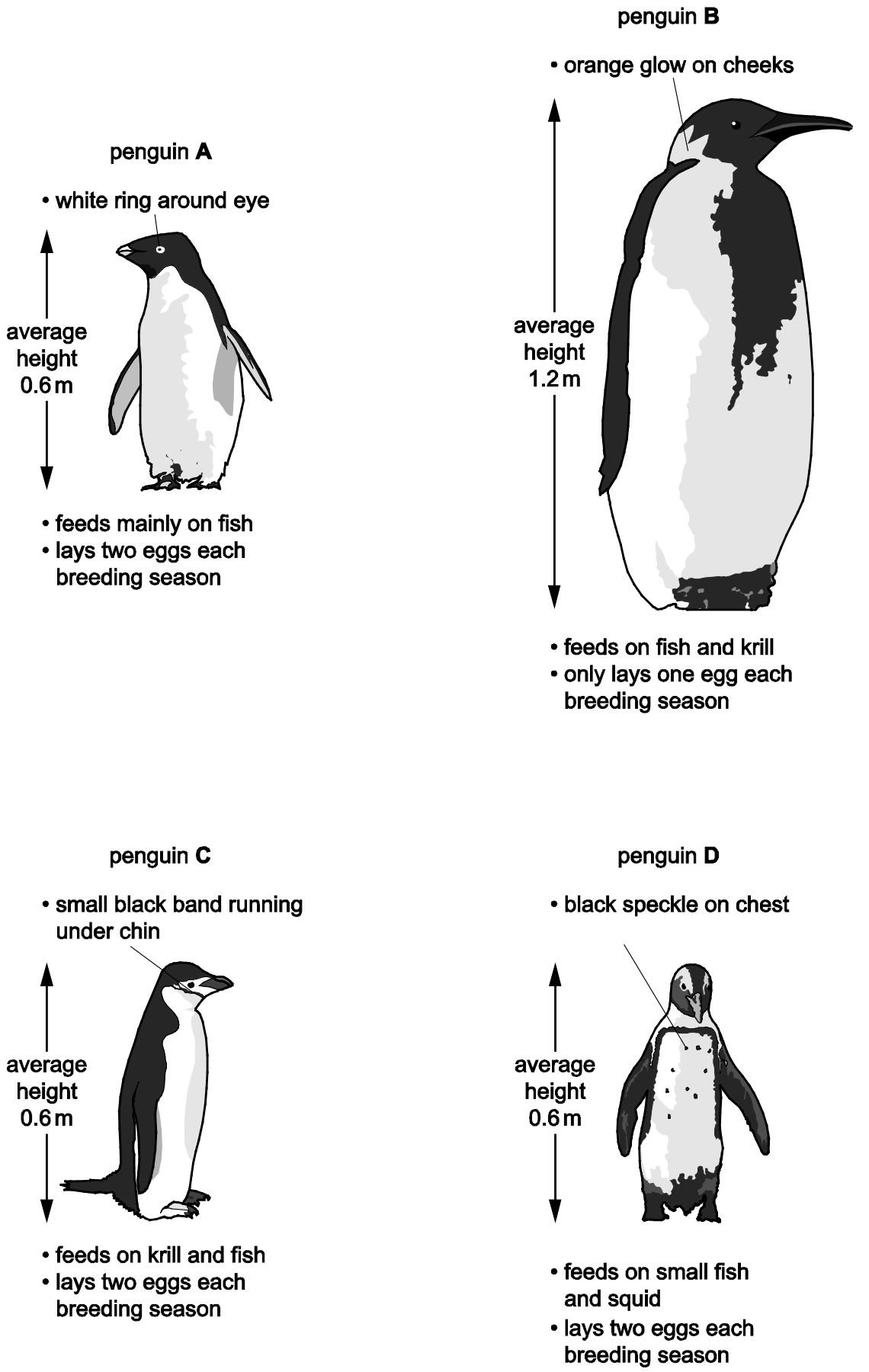

Read the information about different species of penguin.

(a)

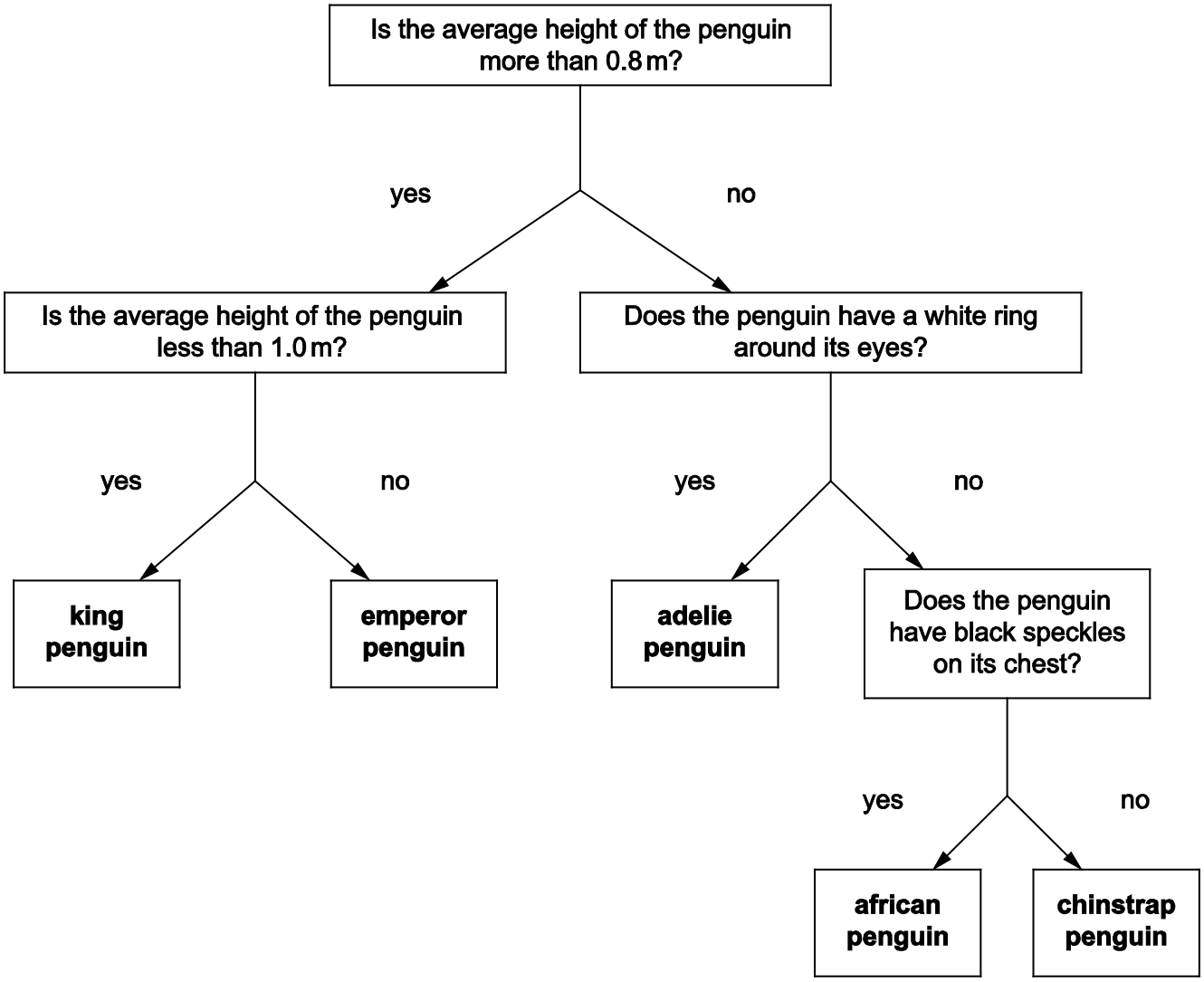

Look at the dichotomous key.

Use the information and the dichotomous key to identify the **four** different species of penguin.

penguin **A** .....

penguin **B** .....

penguin **C** .....

penguin **D** .....

[2]

(b)

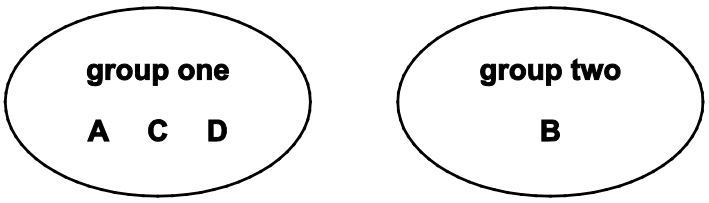

The four different species of penguin have been sorted into two groups using their height.

What other information can be used to sort the penguins into these two groups?

..... [1]

(c) What piece of equipment is used to measure the height of the penguins?

..... [1]

© UCLES 2020

8 Air contains a mixture of gases.

The pie chart shows the percentages of the different gases in clean dry air.

(a)

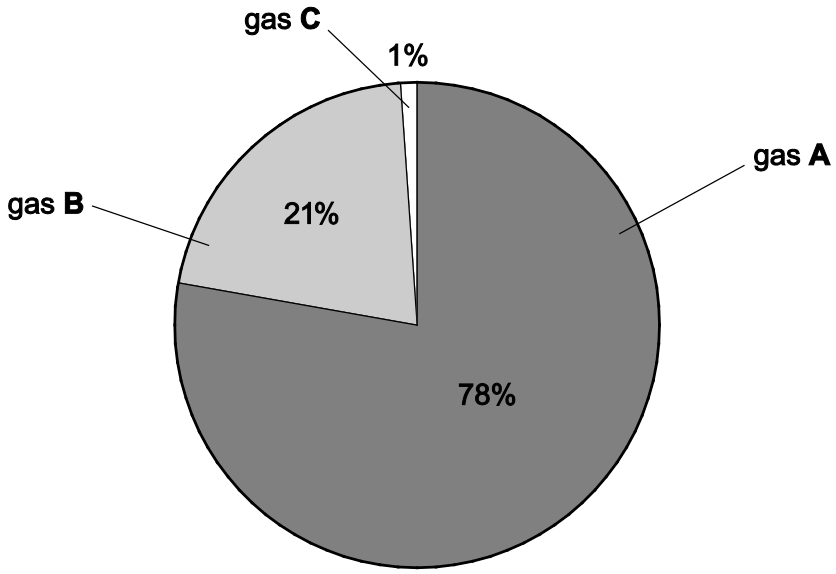

Look at the pie chart.

(i) Name gas **A**.

..... [1]

(ii) Name gas **B**.

..... [1]

(iii) Gas **C** is a mixture of gases. Name one of these gases.

..... [1]

(b) Large areas of rainforest are being cleared by deforestation.

The trees are burnt after they have been cut down.

This increases the percentage of one gas in the surrounding air.

Which gas?

..... [1]

9 Ahmed investigates electrical conductors and electrical insulators.

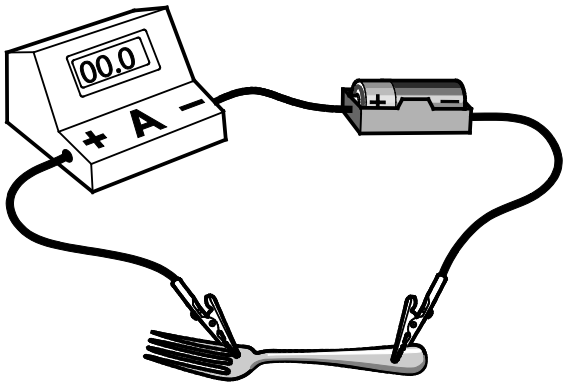

Here is his equipment.

(a)

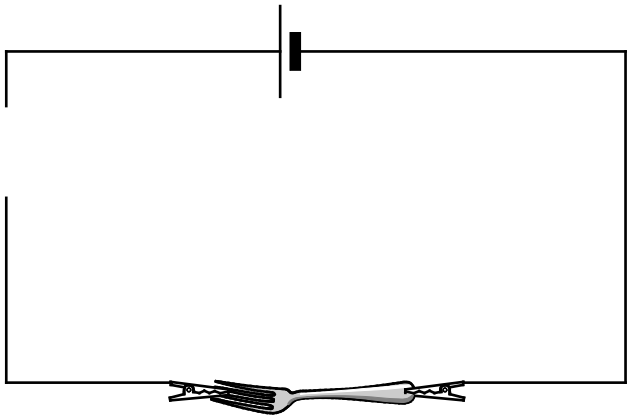

He draws his equipment using electrical symbols.

He forgets to draw one of the electrical symbols.

Complete his diagram.

[1]

(b) Ahmed tests different objects.

Here are his results.

object	electrical conductor	electrical insulator
metal fork	✓	×
wooden spoon	×	✓

Ahmed uses his results to write a conclusion.

Complete his conclusion.

The metal fork is an electrical conductor because it allows particles called

..... to flow through it. [1]

10

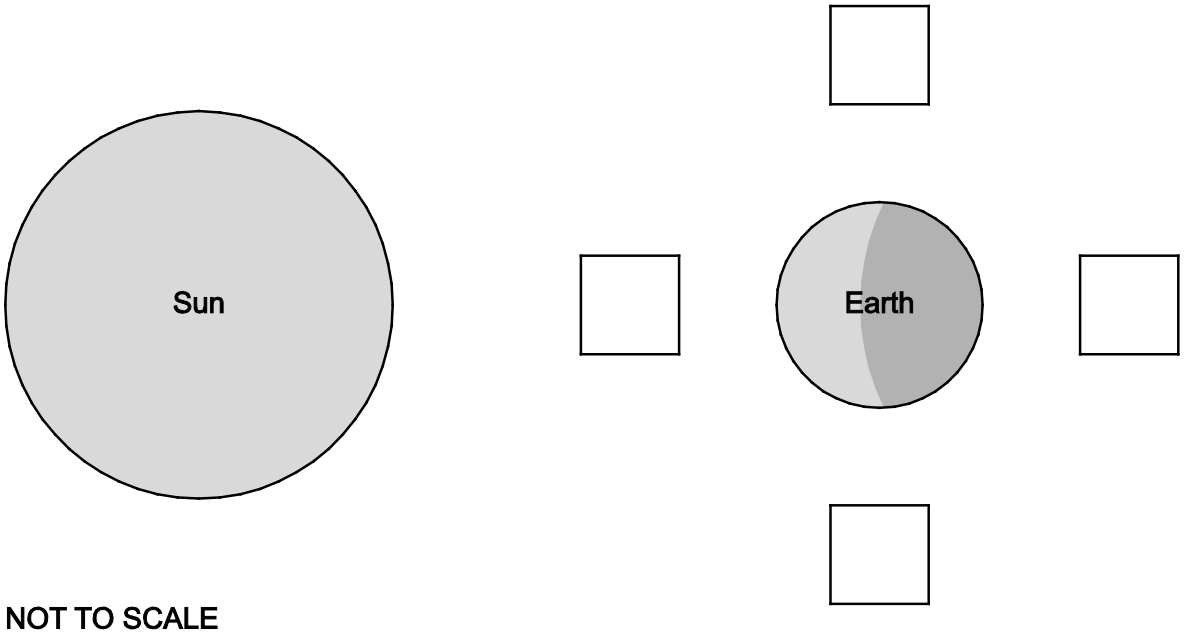

Tick (✓) the correct box to show the position of the Moon during a lunar eclipse.

[1]

11 Jamila and Angelique investigate a type of chemical reaction.

Jamila:

- adds 5 cm^3 of hydrochloric acid to sodium hydroxide solution
- measures the pH of the solution using a pH probe
- adds another 5 cm^3 of hydrochloric acid and measures the pH again
- continues until she has added 40 cm^3 of hydrochloric acid.

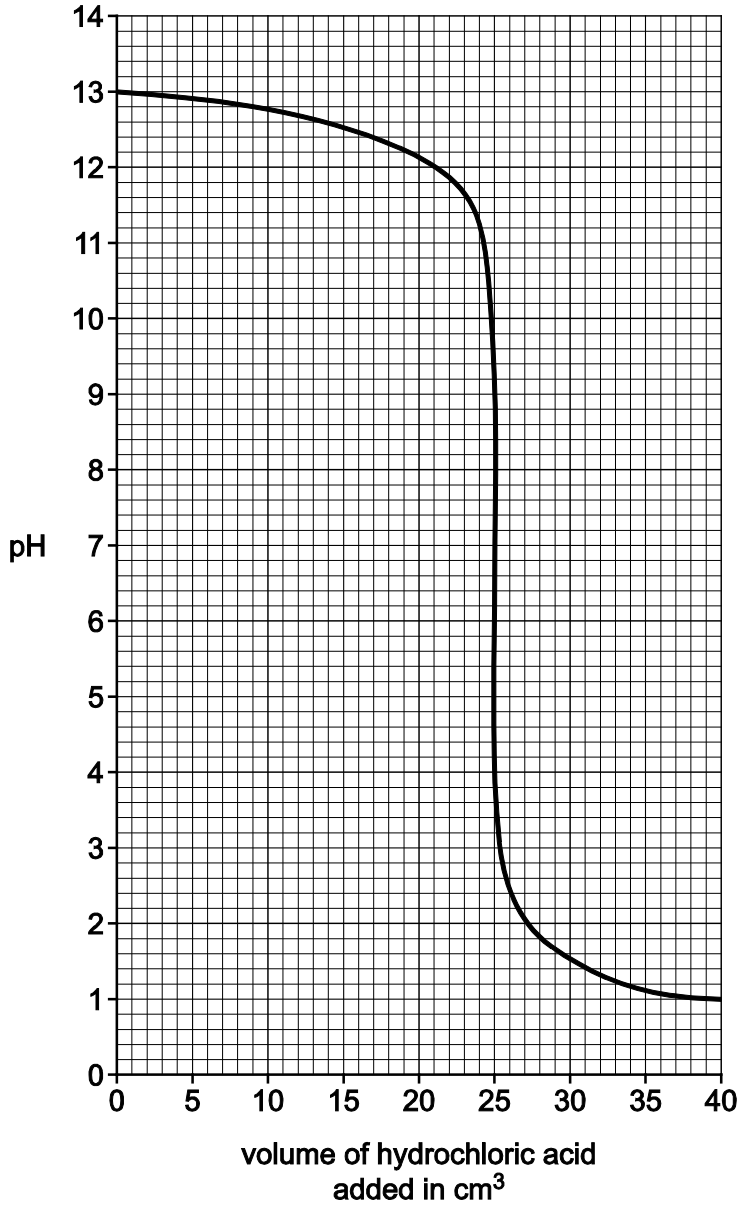

Here are her results.

(a) What is the pH of the sodium hydroxide solution at the start of the experiment?

pH ..... [1]

(b) What does the pH tell you about the sodium hydroxide solution?

Tick (✓) the correct box.

it is acidic	☐	it is alkaline	☐
it is neutral	☐	it is magnetic	☐

[1]

(c) Which type of chemical reaction is Jamila investigating?

..... [1]

(d) Jamila concludes that she needs to add 15 cm^3 of hydrochloric acid to make the pH of the solution pH7.

Is Jamila correct? .....

Explain your answer.

.....

..... [1]

(e) Angelique repeats the experiment.

She uses an indicator instead of the pH probe to measure the pH of the solution.

Which indicator does she use?

..... [1]

(f) Jamila says using the pH probe rather than an indicator will give better results.

Why is Jamila correct?

.....

..... [1]

12

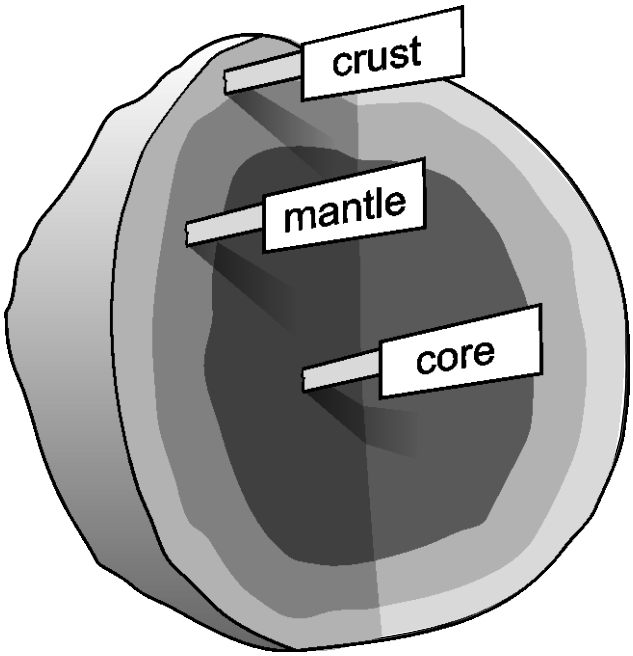

Blessy makes a model of the structure of the Earth using coloured modelling clay.

(a) Write down **two** strengths of using this model to show the structure of the Earth.

1 .....

2 .....

[2]

(b) There are limitations with Blessy's model.

Write down **three** limitations of her model.

1 .....

2 .....

3 .....

[3]

13

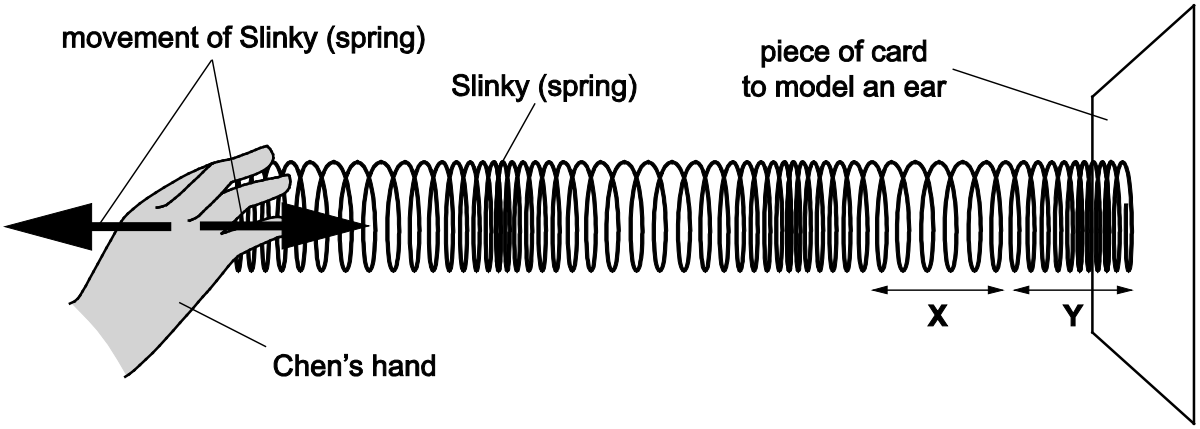

Chen and Priya are using a Slinky (spring) to model a sound wave.

Priya attaches the other end of the Slinky to a piece of card.

Chen moves one end of the Slinky backwards and forwards.

(a) What does Chen's moving hand model?

..... [1]

(b) The Slinky models the movement of air particles in a sound wave.

(i) Name the region labelled **X**.

..... [1]

(ii) Name the region labelled **Y**.

..... [1]

(c) Describe how the particles in a sound wave move.

..... [1]

The Periodic Table of Elements

Key: atomic number / atomic symbol / name / relative atomic mass

Group I	Group II											Group III	Group IV	Group V	Group VI	Group VII	Group VIII
							1 H hydrogen 1										2 He helium 4
3 Li lithium 7	4 Be beryllium 9											5 B boron 11	6 C carbon 12	7 N nitrogen 14	8 O oxygen 16	9 F fluorine 19	10 Ne neon 20
11 Na sodium 23	12 Mg magnesium 24											13 Al aluminium 27	14 Si silicon 28	15 P phosphorus 31	16 S sulfur 32	17 Cl chlorine 35.5	18 Ar argon 40
19 K potassium 39	20 Ca calcium 40	21 Sc scandium 45	22 Ti titanium 48	23 V vanadium 51	24 Cr chromium 52	25 Mn manganese 55	26 Fe iron 56	27 Co cobalt 59	28 Ni nickel 59	29 Cu copper 64	30 Zn zinc 65	31 Ga gallium 70	32 Ge germanium 73	33 As arsenic 75	34 Se selenium 79	35 Br bromine 80	36 Kr krypton 84
37 Rb rubidium 85	38 Sr strontium 88	39 Y yttrium 89	40 Zr zirconium 91	41 Nb niobium 93	42 Mo molybdenum 96	43 Tc technetium –	44 Ru ruthenium 101	45 Rh rhodium 103	46 Pd palladium 106	47 Ag silver 108	48 Cd cadmium 112	49 In indium 115	50 Sn tin 119	51 Sb antimony 122	52 Te tellurium 128	53 I iodine 127	54 Xe xenon 131
55 Cs caesium 133	56 Ba barium 137	57–71 lanthanoids	72 Hf hafnium 178	73 Ta tantalum 181	74 W tungsten 184	75 Re rhenium 186	76 Os osmium 190	77 Ir iridium 192	78 Pt platinum 195	79 Au gold 197	80 Hg mercury 201	81 Tl thallium 204	82 Pb lead 207	83 Bi bismuth 209	84 Po polonium –	85 At astatine –	86 Rn radon –
87 Fr francium –	88 Ra radium –	89–103 actinoids	104 Rf rutherfordium –	105 Db dubnium –	106 Sg seaborgium –	107 Bh bohrium –	108 Hs hassium –	109 Mt meitnerium –	110 Ds darmstadtium –	111 Rg roentgenium –	112 Cn copernicium –	113 Nh nihonium –	114 Fl flerovium –	115 Mc moscovium –	116 Lv livermorium –	117 Ts tennessine –	118 Og oganesson –

lanthanoids	57 La lanthanum 139	58 Ce cerium 140	59 Pr praseodymium 141	60 Nd neodymium 144	61 Pm promethium –	62 Sm samarium 150	63 Eu europium 152	64 Gd gadolinium 157	65 Tb terbium 159	66 Dy dysprosium 163	67 Ho holmium 165	68 Er erbium 167	69 Tm thulium 169	70 Yb ytterbium 173	71 Lu lutetium 175
actinoids	89 Ac actinium –	90 Th thorium 232	91 Pa protactinium 231	92 U uranium 238	93 Np neptunium –	94 Pu plutonium –	95 Am americium –	96 Cm curium –	97 Bk berkelium –	98 Cf californium –	99 Es einsteinium –	100 Fm fermium –	101 Md mendelevium –	102 No nobelium –	103 Lr lawrencium –

The volume of one mole of any gas is 24 dm^3 at room temperature and pressure (r.t.p.).

Copyright © UCLES, 2020
Cambridge Assessment International Education is part of the Cambridge Assessment Group. Cambridge Assessment is the brand name of the University of Cambridge Local Examinations Syndicate (UCLES), which itself is a department of the University of Cambridge.

Permission to reproduce items where third-party owned material protected by copyright is included has been sought and cleared where possible. Every reasonable effort has been made by the publisher (UCLES) to trace copyright holders, but if any items requiring clearance have unwittingly been included, the publisher will be pleased to make amends at the earliest possible opportunity.